Name: _____ Date: _____

Multiplication Arrays

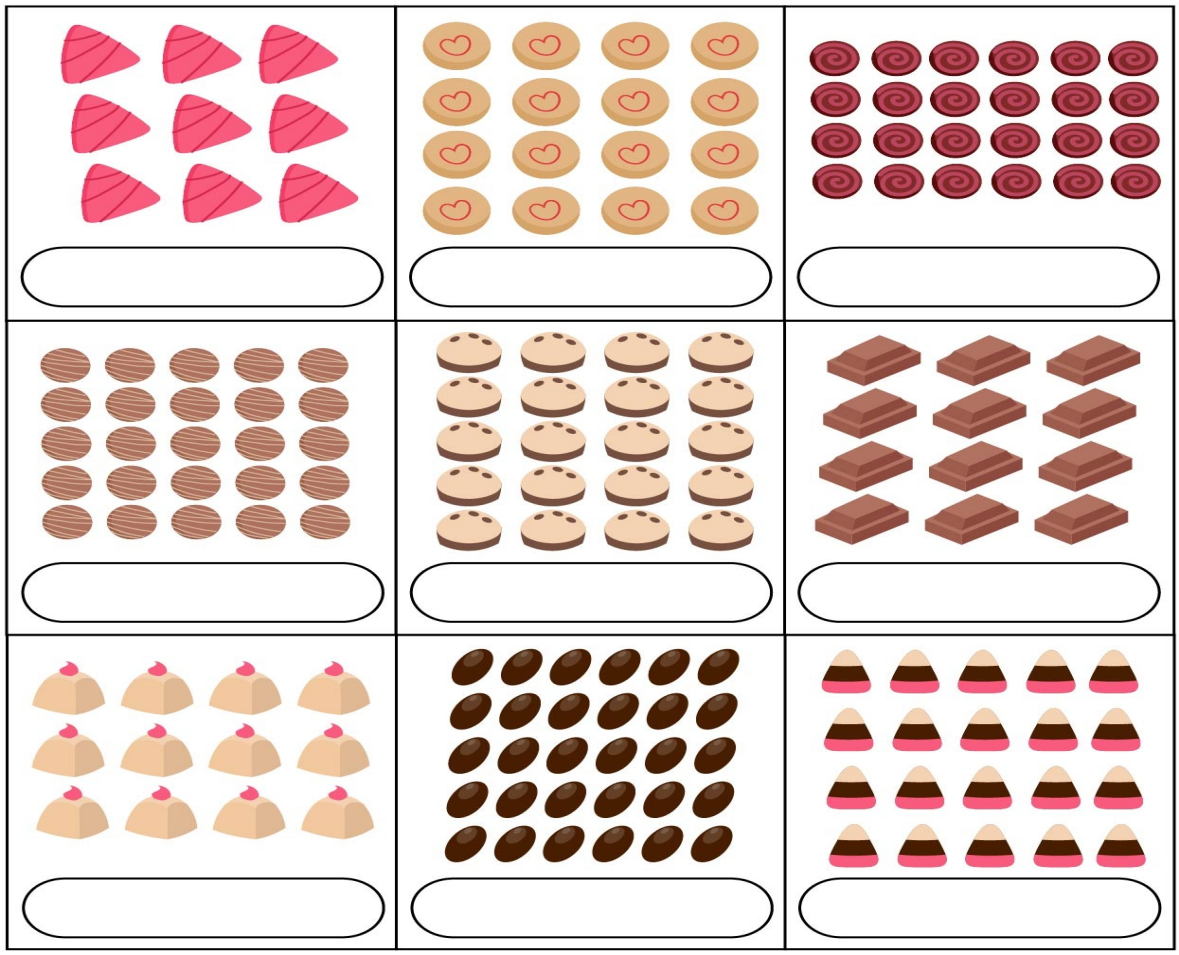

Write a number sentence for each array.