Name: _____ Date: _____

Addition and Subtraction

Count the superhero images in each group and write the number on the line under them.
Write the result of each equation on the answer line.

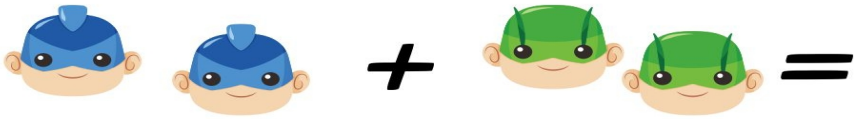

_____ + _____ = _____

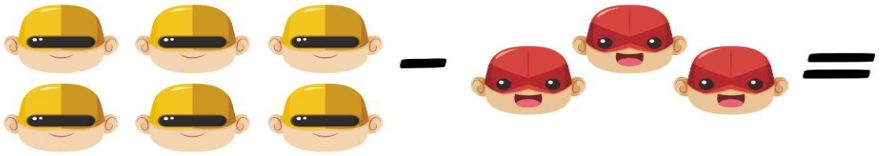

_____ − _____ = _____

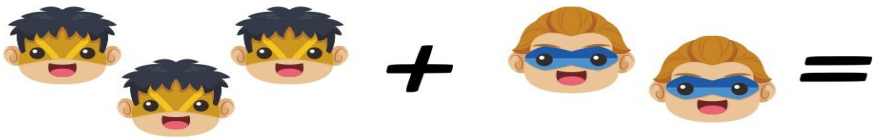

_____ + _____ = _____

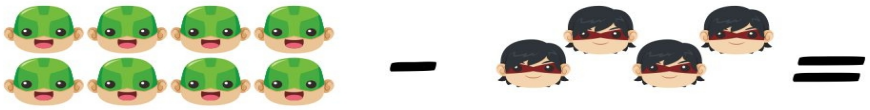

_____ − _____ = _____