Name:

Date:

ARRAYS OF FRUIT

Directions: Write and solve an addition sentence for each array.

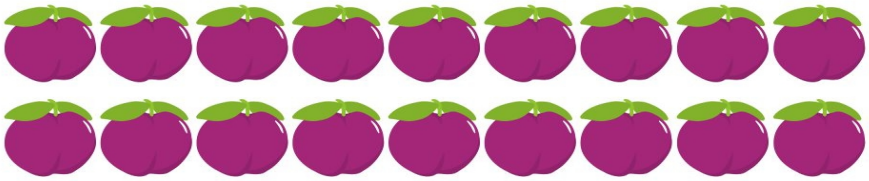	Answer
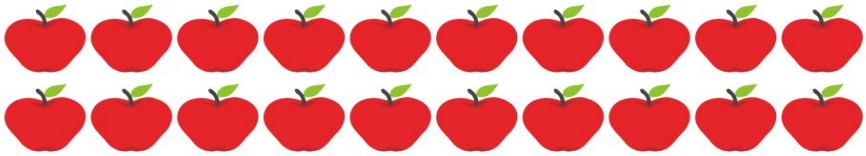	Answer
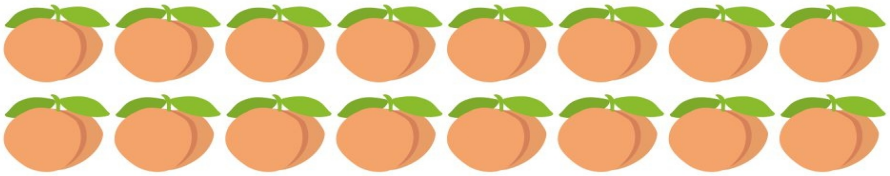	Answer
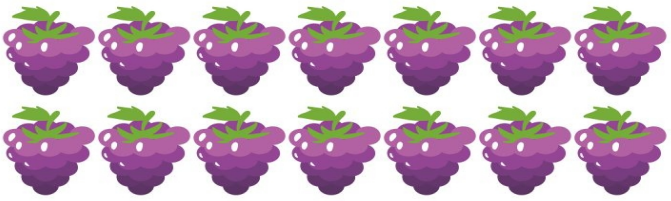	Answer
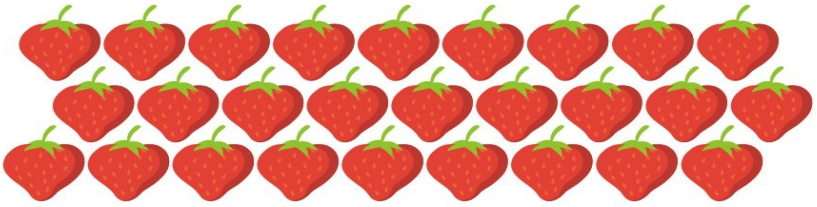	Answer